Naam: ……

De dobbelsteen

Hoeveel is er gegooid?

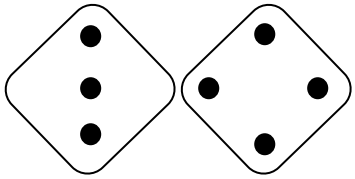

…**3**… + …**4**… = ……..

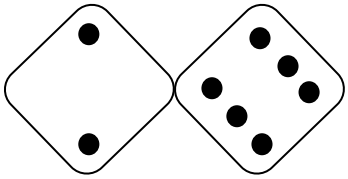

…… + …… = ……

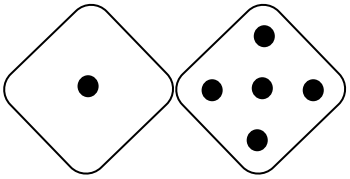

…… + …… = ……

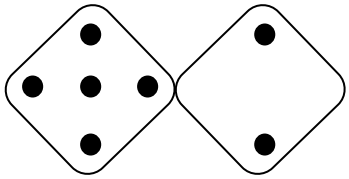

…… + …… = ……

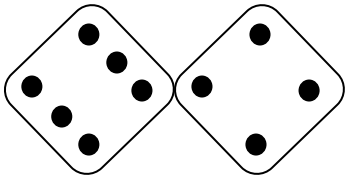

…… + …… = ……

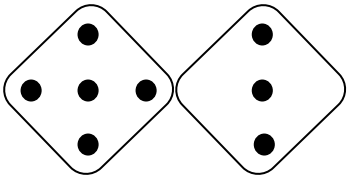

…… + …… = ……

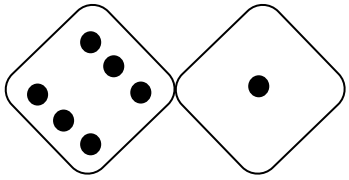

…… + …… = ……

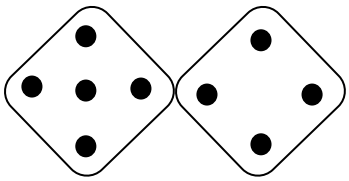

…… + …… = ……

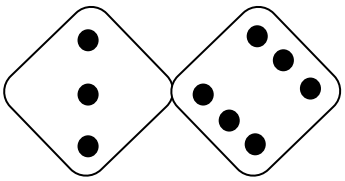

…… + …… = ……

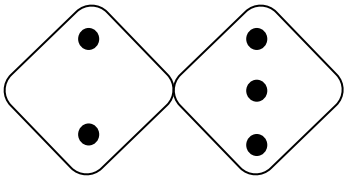

…… + …… = ……

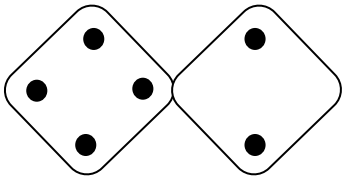

…… + …… = ……

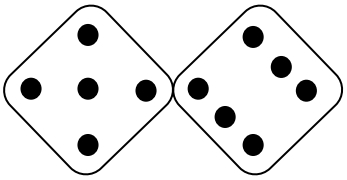

…… + …… = ……